Identify, Represent and Estimate

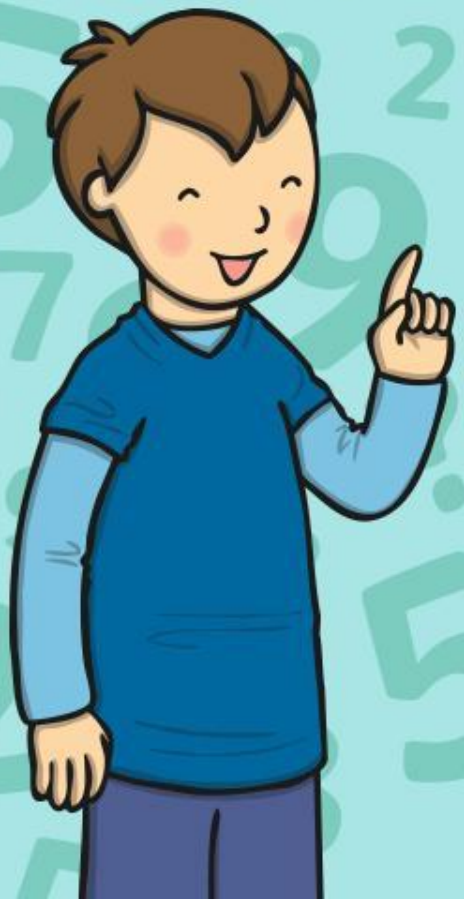

REGENT STUDIES
Focused education on life's walk!
www.regentstudies.com

Representing Numbers on a Blank Number Line

1. Representing numbers on a 0-100 number line.
2. Estimating numbers on a 0-100 number line.
3. Representing numbers on different number lines.
4. Estimating numbers on different number lines.

REGENT STUDIES
Focused education on life's walk!
www.regentstudies.com

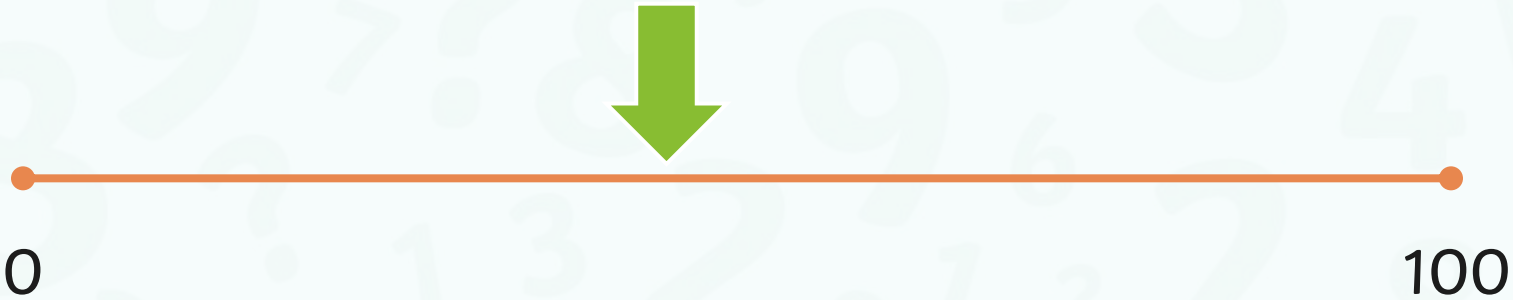

Represent the following number on a 0-100 number line.

45

answer

menu

next

REGENT STUDIES
Focused education on life's walk!
www.regentstudies.com

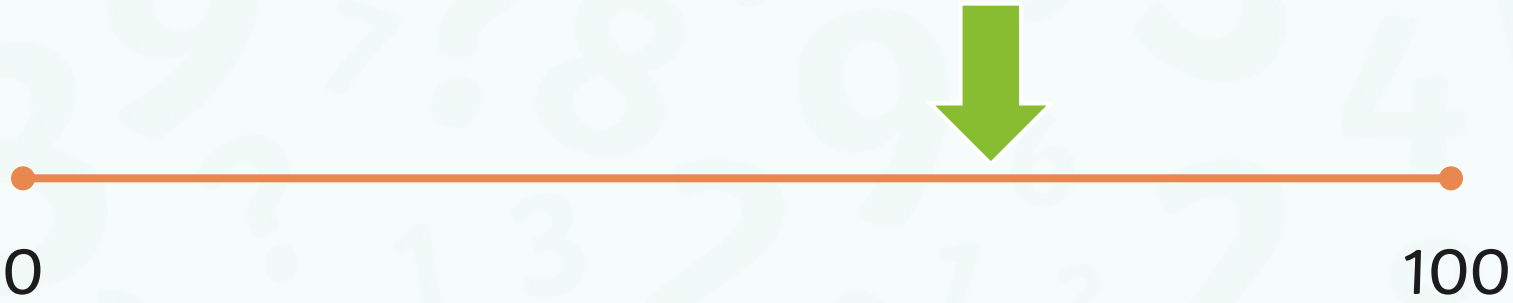

Represent the following number on a 0-100 number line.

68

answer

menu

next

REGENT STUDIES
Focused education on life's walk!
www.regentstudies.com

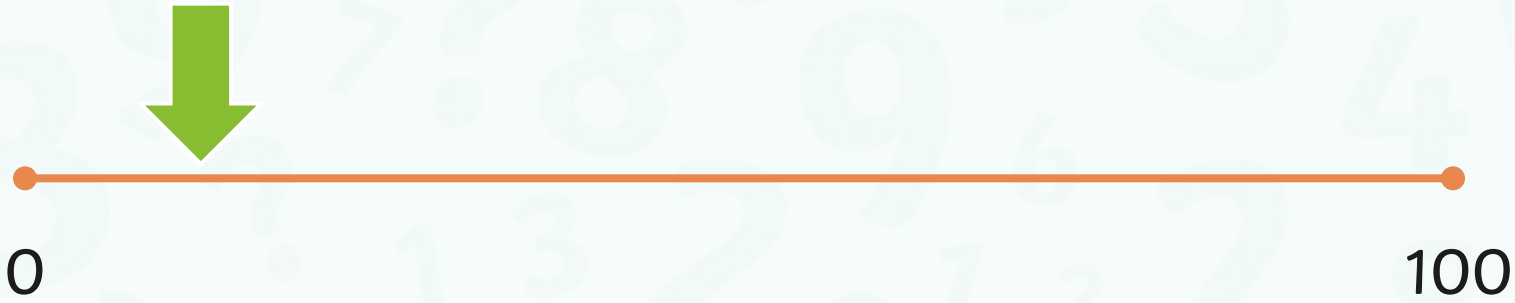

Represent the following number on a 0-100 number line.

12

answer

menu

next

REGENT STUDIES
Focused education on life's walk!
www.regentstudies.com

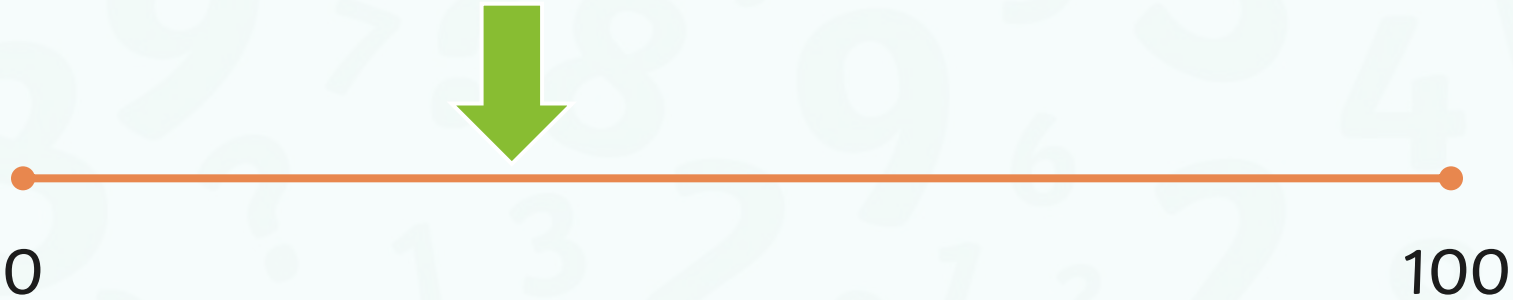

Represent the following number on a 0-100 number line.

34

answer

menu

next

REGENT STUDIES
Focused education on life's walk!
www.regentstudies.com

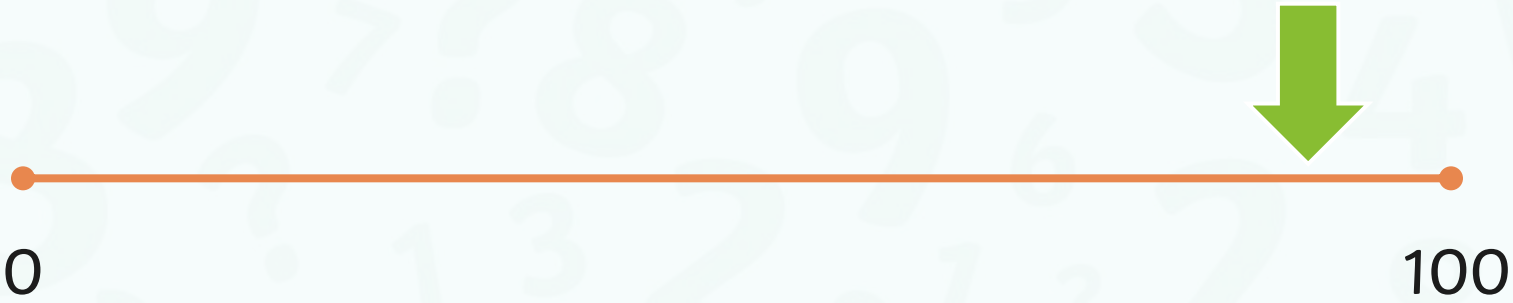

Represent the following number on a 0-100 number line.

90

answer

menu

REGENT STUDIES
Focused education on life's walk!
www.regentstudies.com

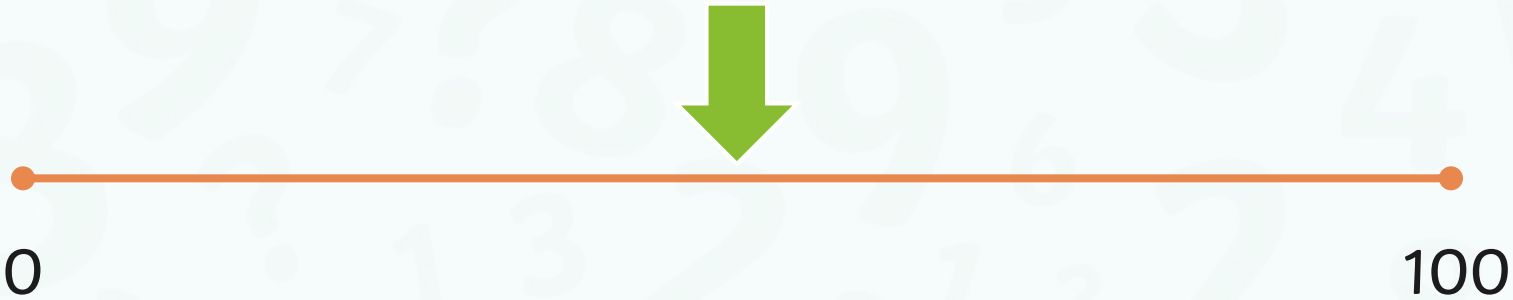

Estimate the following number on a 0-100 number line.

50

answer

menu

next

REGENT STUDIES
Focused education on life's walk!
www.regentstudies.com

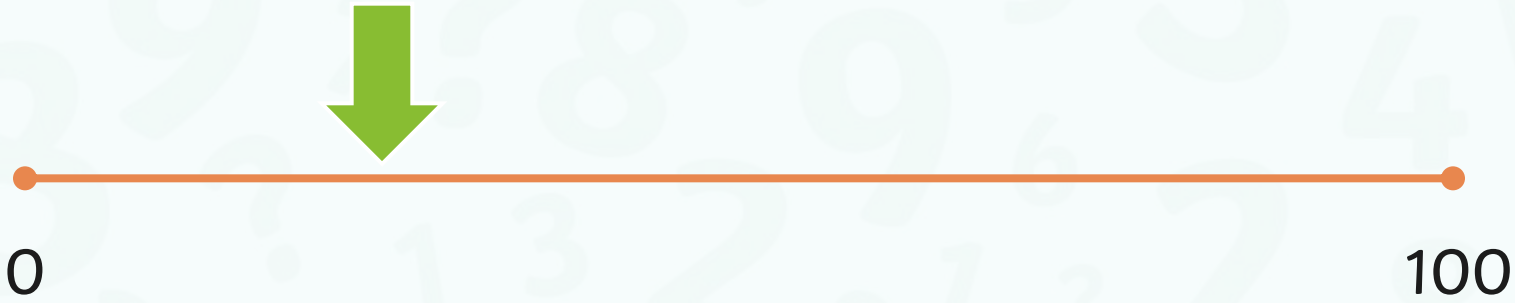

Estimate the following number on a 0-100 number line.

25

answer

menu

next

REGENT STUDIES
Focused education on life's walk!
www.regentstudies.com

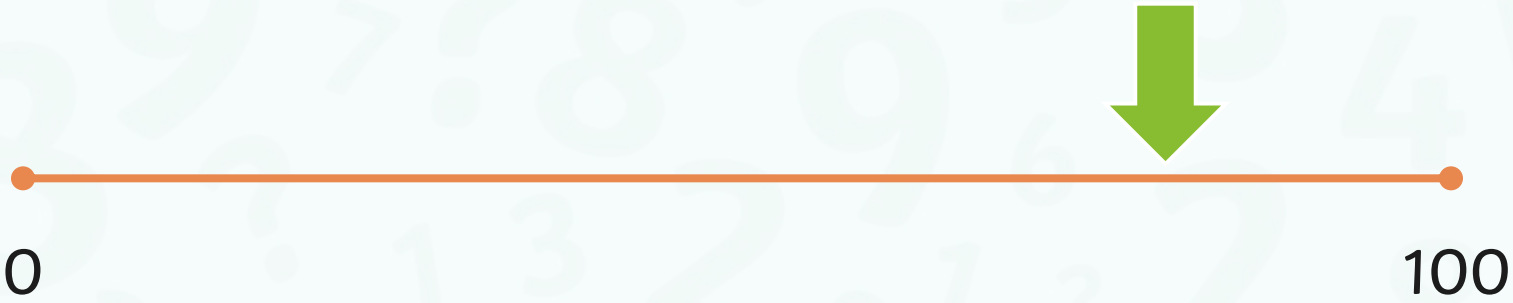

Estimate the following number on a 0-100 number line.

80

answer

menu

next

REGENT STUDIES
Focused education on life's walk!
www.regentstudies.com

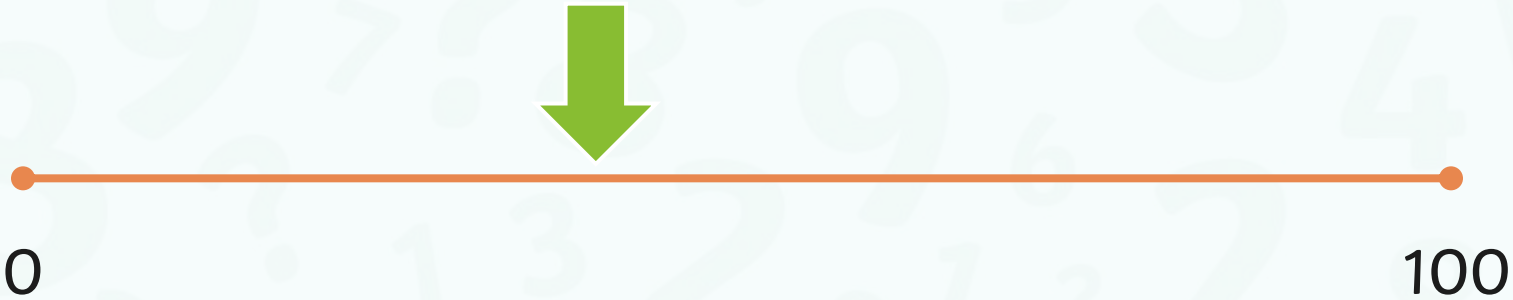

Estimate the following number on a 0-100 number line.

40

answer

menu

next

REGENT STUDIES
Focused education on life's walk!
www.regentstudies.com

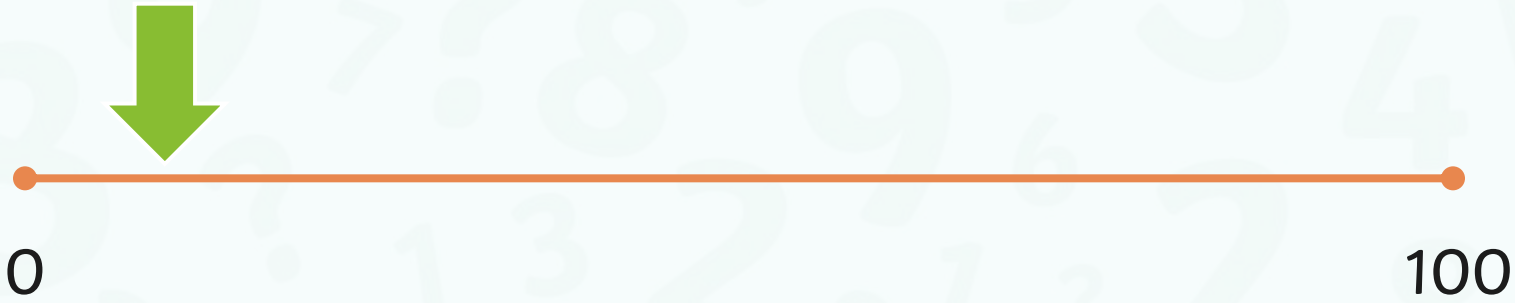

Estimate the following number on a 0-100 number line.

10

answer

menu

REGENT STUDIES
Focused education on life's walk!
www.regentstudies.com

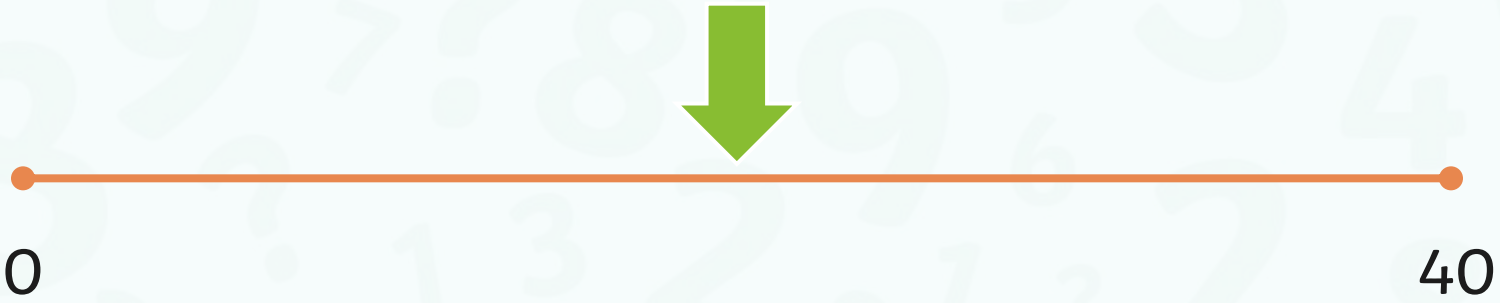

Represent the following number on a 0-40 number line.

20

answer

menu

next

REGENT STUDIES
Focused education on life's walk!
www.regentstudies.com

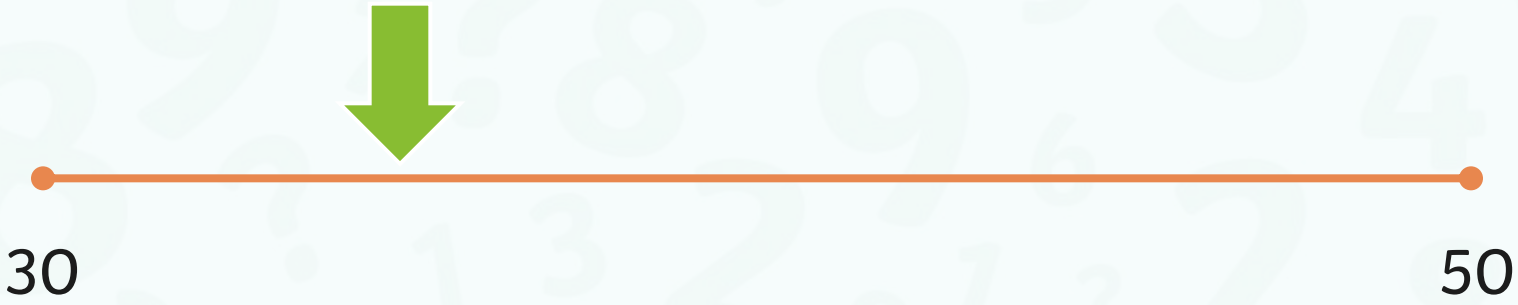

Represent the following number on a 30-50 number line.

35

answer

menu

next

REGENT STUDIES
Focused education on life's walk!
www.regentstudies.com

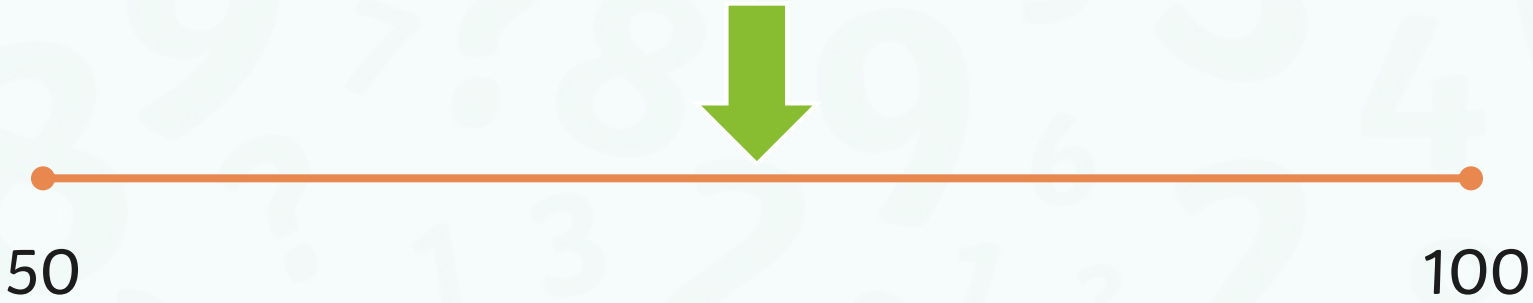

Represent the following number on a 50-100 number line.

75

answer

menu

next

REGENT STUDIES
Focused education on life's walk!
www.regentstudies.com

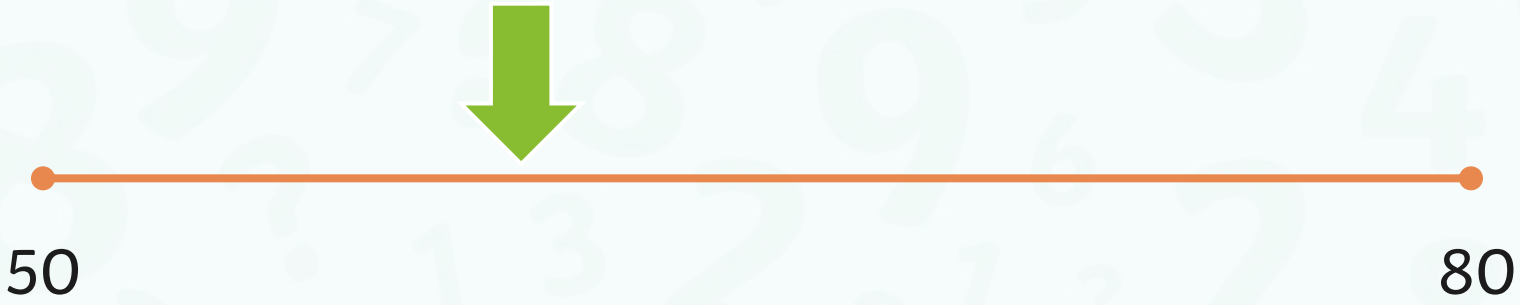

Represent the following number on a 50-80 number line.

60

answer

menu

next

REGENT STUDIES
Focused education on life's walk!
www.regentstudies.com

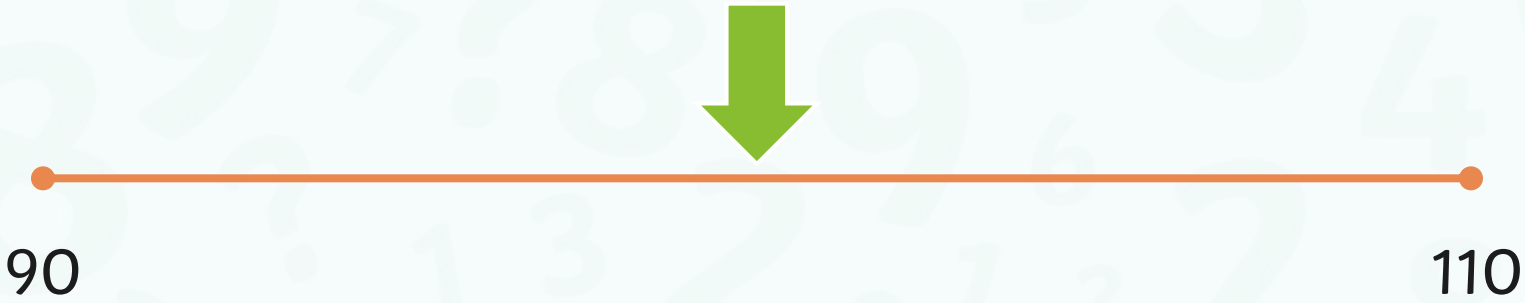

Represent the following number on a 90-110 number line.

100

answer

menu

REGENT STUDIES
Focused education on life's walk!
www.regentstudies.com

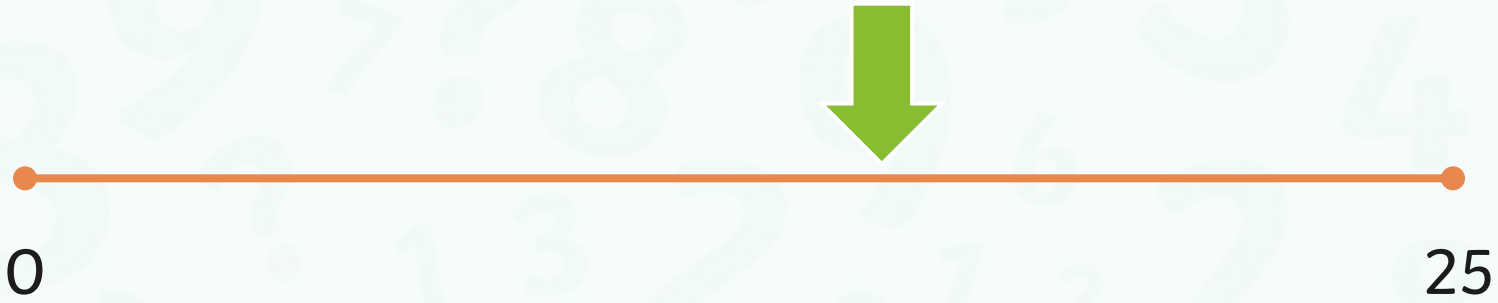

Estimate the following number on a 0-25 number line.

15

answer

menu

next

REGENT STUDIES
Focused education on life's walk!
www.regentstudies.com

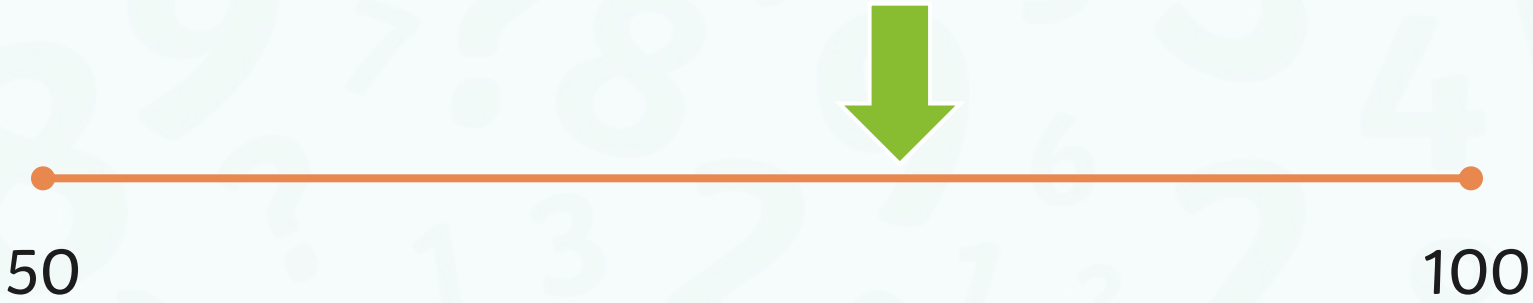

Estimate the following number on a 50-100 number line.

80

answer

menu

next

REGENT STUDIES
Focused education on life's walk!
www.regentstudies.com

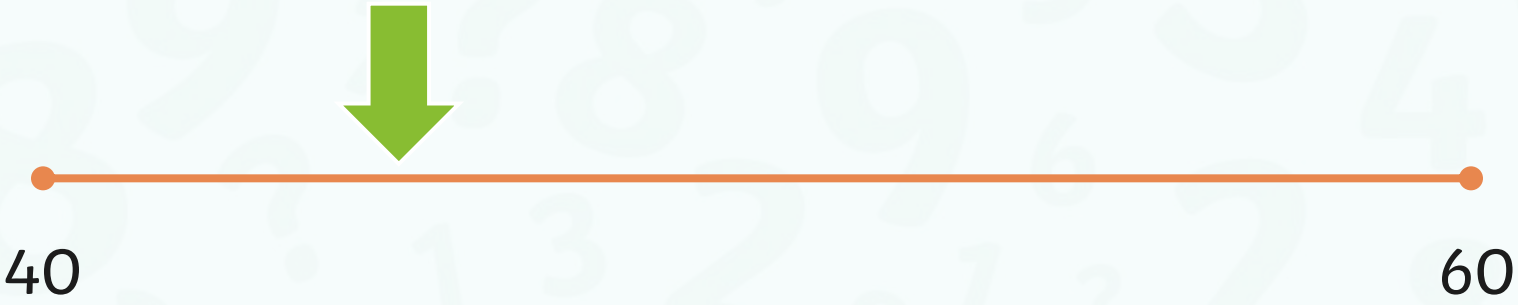

Estimate the following number on a 40-60 number line.

45

answer

menu

next

REGENT STUDIES
Focused education on life's walk!
www.regentstudies.com

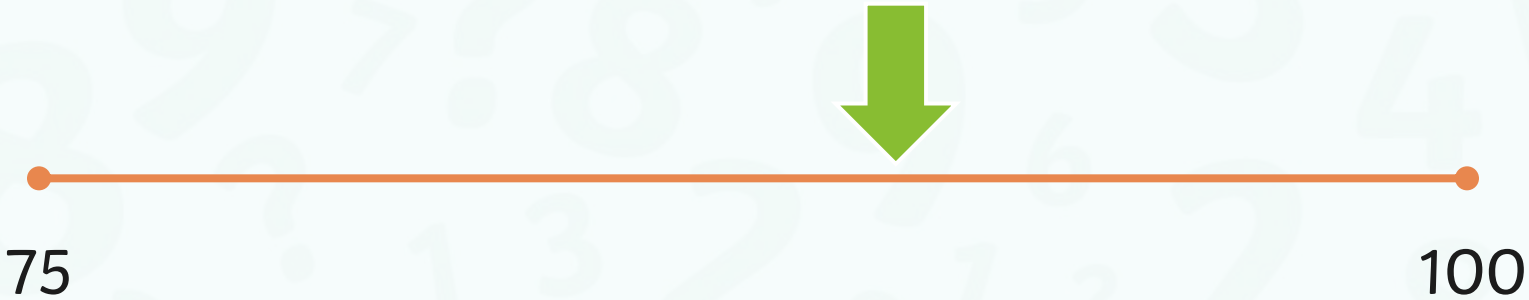

Estimate the following number on a 75-100 number line.

90

answer

menu

next

REGENT STUDIES
Focused education on life's walk!
www.regentstudies.com

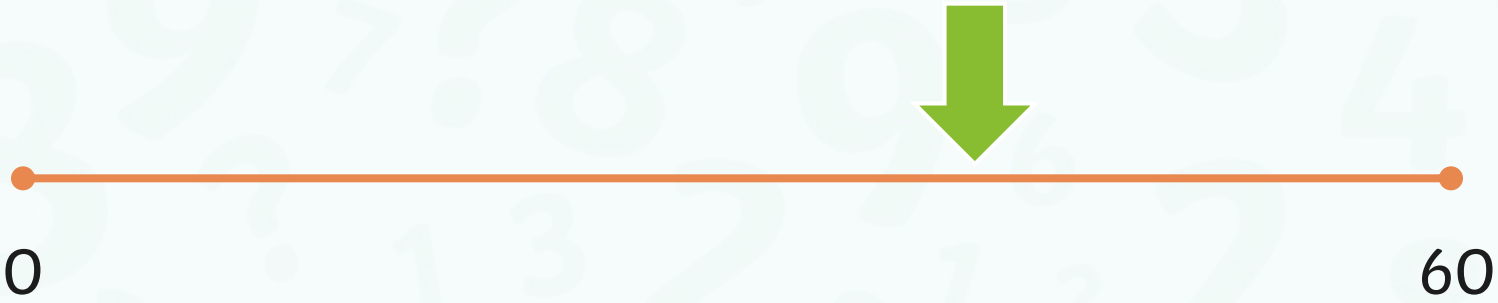

Estimate the following number on a 0-60 number line.

40

answer

menu

REGENT STUDIES
Focused education on life's walk!
www.regentstudies.com

REGENT STUDIES
Focused education on life's walk!
www.regentstudies.com

Representing Numbers

Draw an arrow to show the following numbers on the 0-100 number lines.

45

0 100

13

0 100

98

0 100

75

0 100

26

0 100

57

0 100

24

0 100

87

0 100

REGENT STUDIES
Focused education on life's walk!
www.regentstudies.com

Representing Numbers

Draw an arrow to show the following numbers on the number lines.

73

50 100

85

70 100

35

30 50

19

10 30

44

20 50

57

50 70

63

45 65

81

75 90

REGENT STUDIES
Focused education on life's walk!
www.regentstudies.com

Representing Numbers

Draw an arrow to show the following numbers on the 0-100 number lines.

45

0 100

13

0 100

98

0 100

75

0 100

26

0 100

57

0 100

24

0 100

87

0 100

REGENT STUDIES
Focused education on life's walk!
www.regentstudies.com

Representing Numbers

Draw an arrow to show the following numbers on the number lines.

73

50 100

85

70 100

35

30 50

19

10 30

44

20 50

57

50 70

63

45 65

81

75 90

REGENT STUDIES
Focused education on life's walk!
www.regentstudies.com